Fill in the missing numbers.

a)

200		300	350	

b)

	220	240		

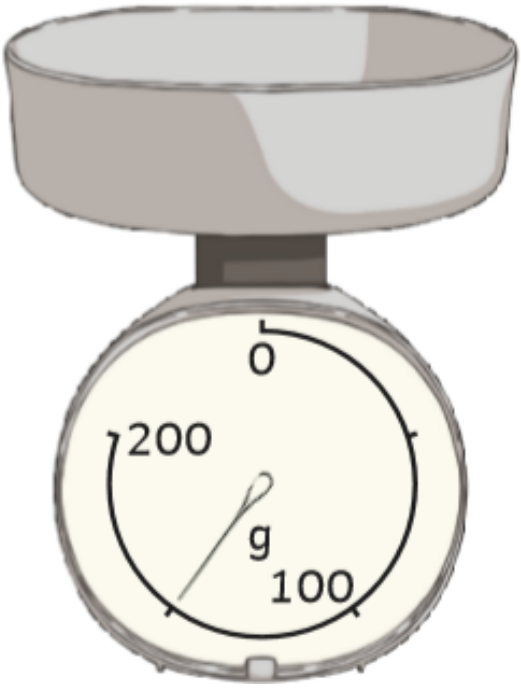

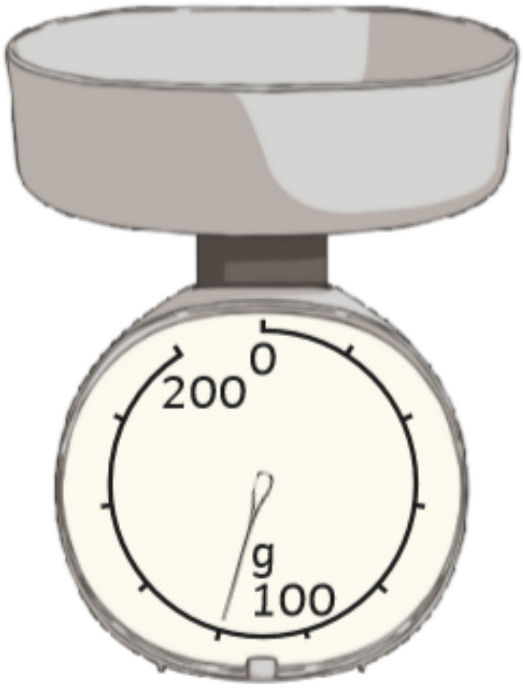

What measurement is each scale showing?

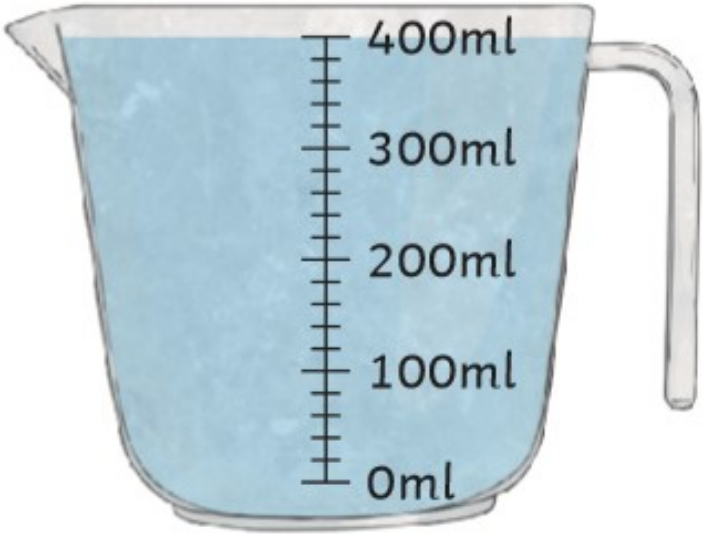

The beaker contains 400ml of water. If I pour out 80ml, how much is left?

How many 25p stickers can I buy with £3?

100			
25	25	25	25

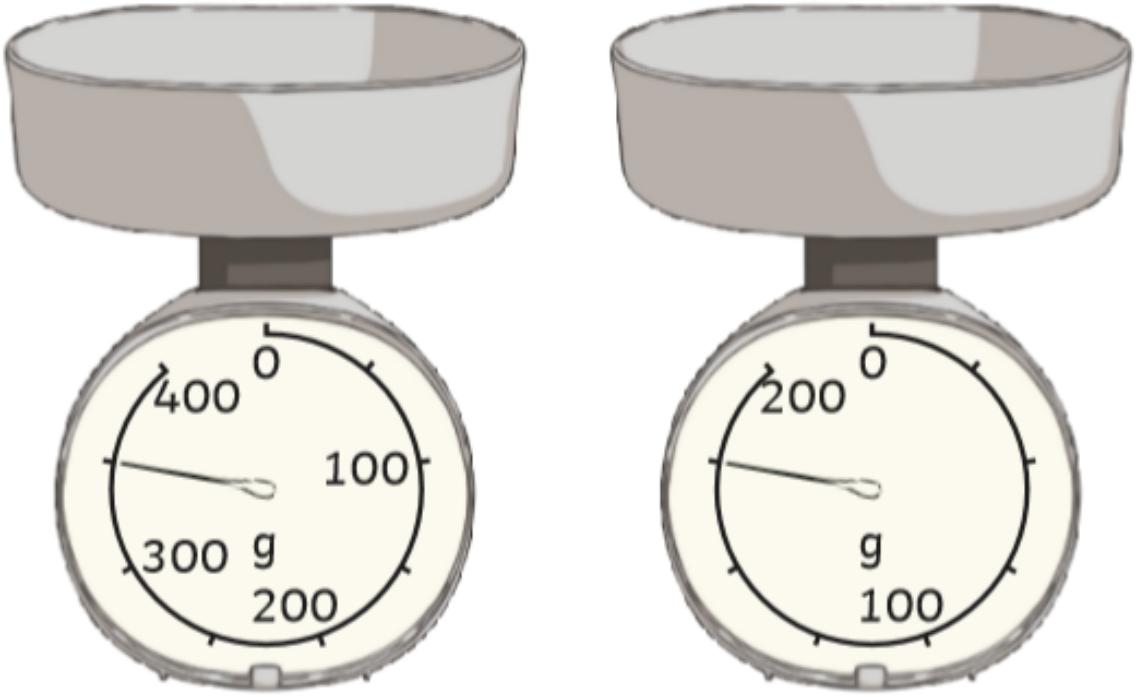

Meera thinks that these two measurement scales show the same value because the arrows are in the same position. Is she correct?

Hasim has 200g of strawberries. He wants to share them equally between 5 people. Explain how Hasim could do this by dividing 100 into equal parts.

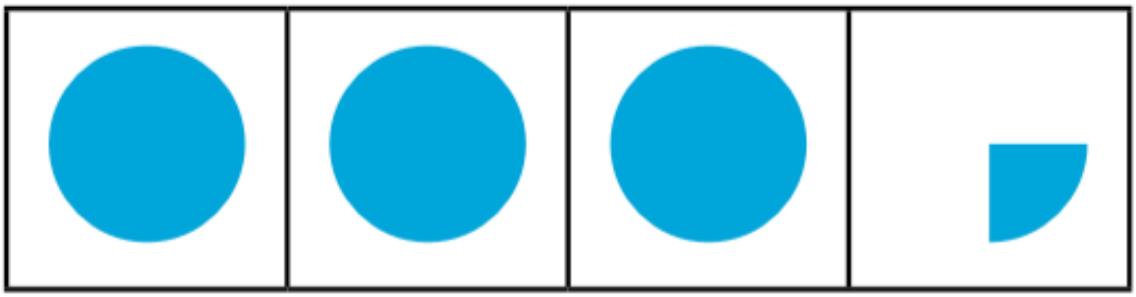

This pictogram shows how many cars are parked in a car park.

Number of Cars

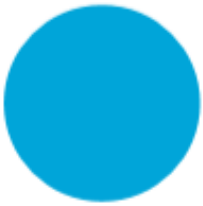 = 100 cars

Explain how you can use dividing into equal parts to know that there are fewer than 350 cars.