I can compare numbers to 3.

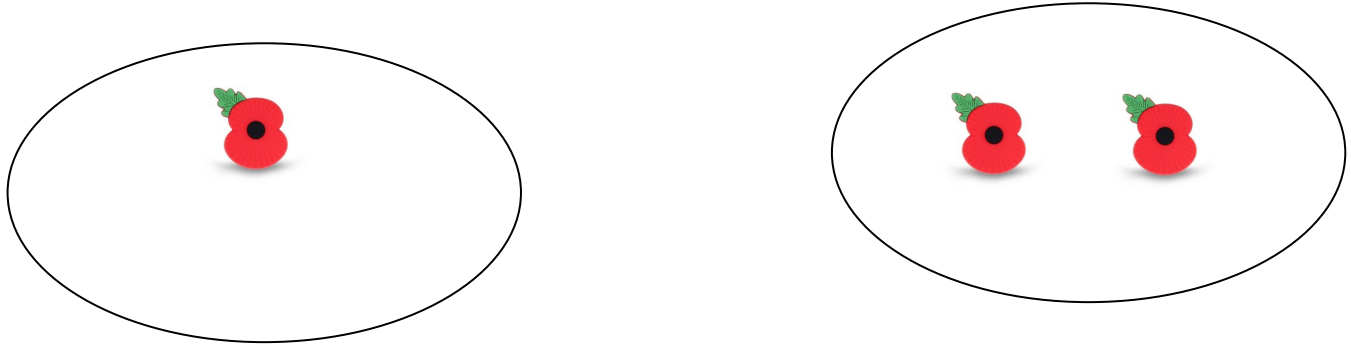

Which group has more?

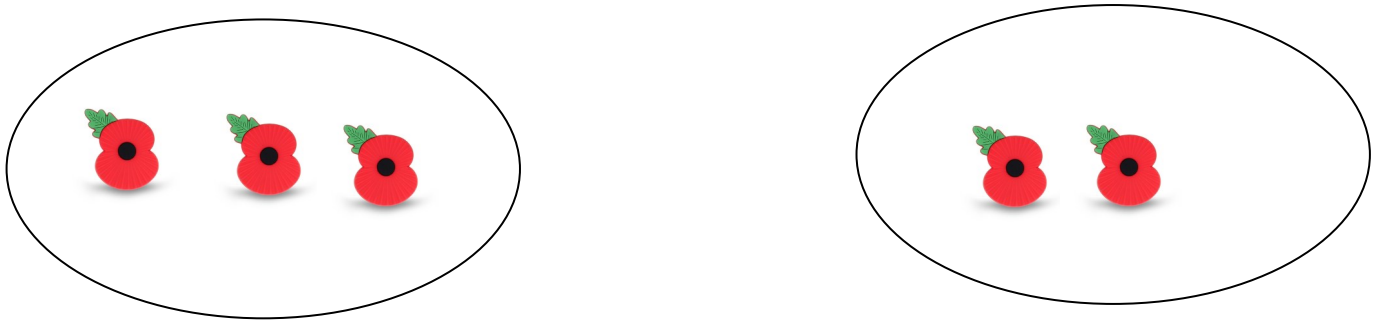

Which group has fewer?

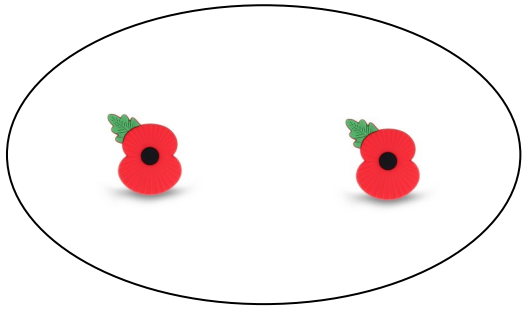

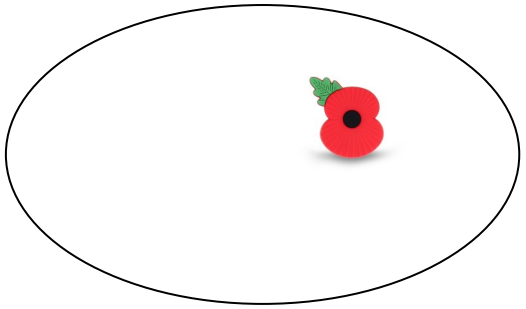

Which group has more?

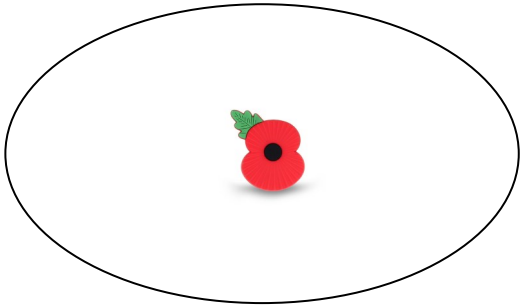

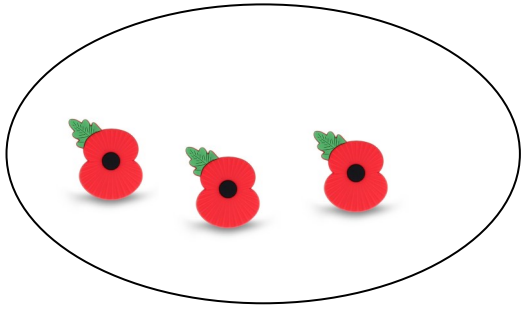

Which group has fewer?