Finding Halves

Write or draw the answer in the circles

Halve 4 apples

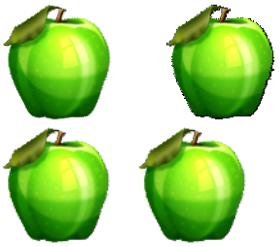

Halve 2 footballs

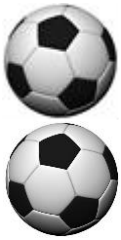

Halve 6 oranges

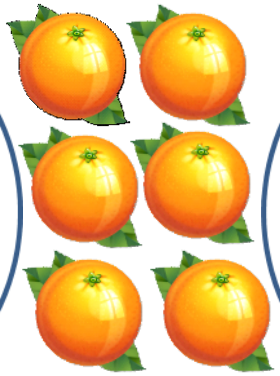