# Add a 2-digit and a 1-digit number – crossing ten

**1**

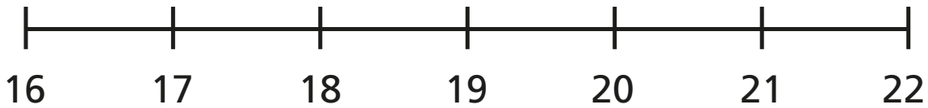

**a)** Use the number line to complete the calculations.

16 + 1 = ☐ 16 + 4 = ☐

16 + 2 = ☐ 16 + 5 = ☐

16 + 3 = ☐ 16 + 6 = ☐

**b)** Work out 16 + 7

16 + 7 = ☐

Talk to a partner about how you did it.

**2** Use number bonds to complete the additions.

The first one has been done for you.

**a)**

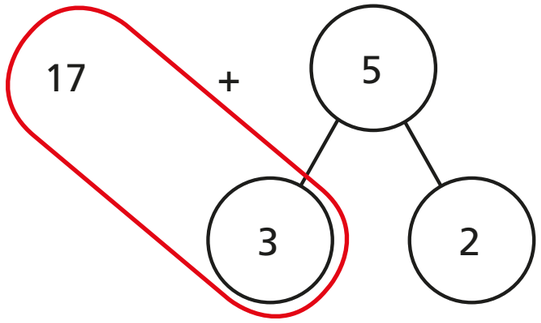


20 + 2 = 22

**b)**

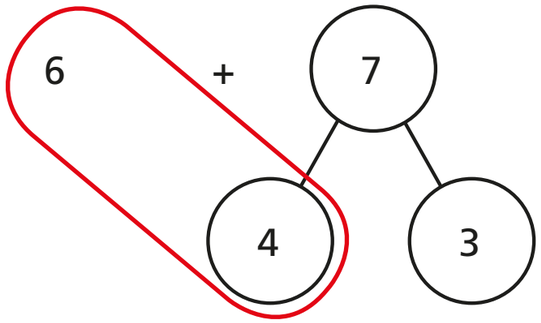


10 + 3 = ☐

**c)**

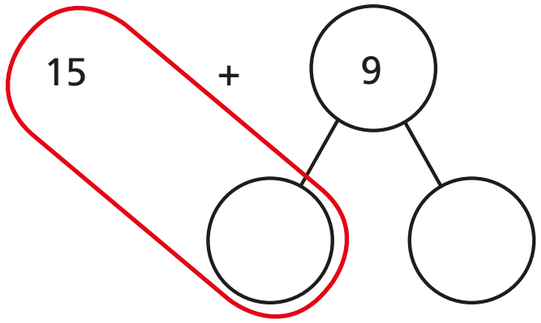


☐ + ☐ = ☐

© White Rose Maths 2019

**3** Complete the additions.

a) 14 + 9 = ☐

b) 18 + 4 = ☐

c) 19 + 6 = ☐

d) 7 + 15 = ☐

e) 4 + 19 = ☐

f) 18 + 3 = ☐

**4** Which two representations show 10?

Tick your answer.

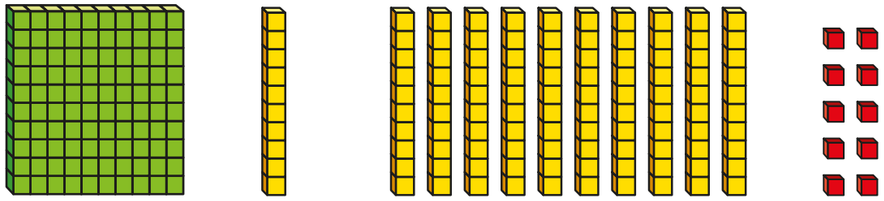

☐ ☐ ☐ ☐

What is the same about the two representations?

What is different?

**5** Complete the additions.

a)

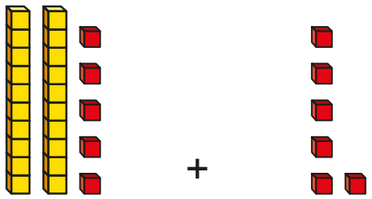

+ = ☐

b)

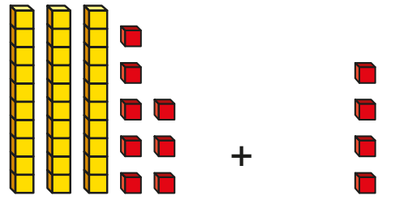

+ = ☐

c)

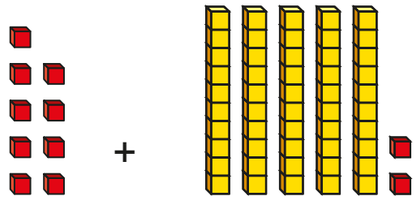

+ = ☐

d)

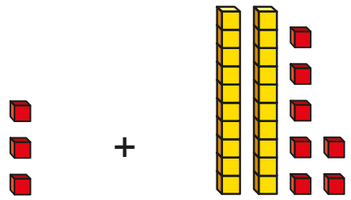

+ = ☐

**6** Complete the number sentences.

a) 25 + 6 = ☐

b) 38 + 4 = ☐

c) 9 + 52 = ☐

d) 3 + 27 = ☐

e) 74 + 9 = ☐

f) 64 + 9 = ☐

g) 54 + 8 = ☐

h) 4 + 58 = ☐

© White Rose Maths 2019